CS504-MIDTERM SOLVED MCQS WITH REFERENCES

Virtual University

Muhammad Moaaz Siddiq – MCS (2nd)
mc100401285@Gmail.com
Campus:- Institute of E-Learning & Modern Studies (IEMS) Samundari

Muhammad Moaaz Siddiq – MCS (2nd)
mc100401285@Gmail.com
Campus:- Institute of E-Learning & Modern Studies (IEMS) Samundari

MIDTERM EXAMINATION
2010

Question No: 1 (Marks: 1) - Please choose one
By following modern system engineering practices simulation of reactive systems is no longer necessary
► True
► False click here for detail

Question No: 2 (Marks: 1) - Please choose one
The state transition diagram
► depicts relationships between data objects
► depicts functions that transform the data flow
► indicates how data are transformed by the system
► indicates system reactions to external events click here for detail

Question No: 3 (Marks: 1) - Please choose one
Control flow diagrams are
► needed to model event driven systems. Click here for detail
► required for all systems
► used in place of data flow diagrams
► useful for modeling user interfaces

Question No: 4 (Marks: 1) - Please choose one
A change becomes ---------- because of close presence of data and functions
► Localized (page 81)
► Private
► Global
► Accessible

Question No: 5 (Marks: 1) - Please choose one
A complex System evolves from a
► smaller system page 83 click here for detail
► medium sysetem
► bigger system
► non of the given

Muhammad Moaaz Siddiq – MCS (2nd)
mc100401285@Gmail.com
Campus:- Institute of E-Learning & Modern Studies (IEMS) Samundari

Question No: 6 (Marks: 1) - Please choose one
Coupling is a measure of ----------of a module or component.
► Independent (Page 71)
► Dependent
► Closeness
► All of the given

Question No: 7 (Marks: 1) - Please choose one
Software Maintenance phase involves
► Debugging
► Adding new features
► making changes
► all of the given click here for detail

Question No: 8 (Marks: 1) - Please choose one
The hardest single part of building a software system is deciding precisely ---------- to build.
► what (Page 17)
► How
► When
► Why

Question No: 9 (Marks: 1) - Please choose one
Interaction Diagrams depict the ---------- Behavior of the system
► Static
► Dynamic (Page 106)
► Active
► Non of the above

Question No: 10 (Marks: 1) - Please choose one
In Sequence Diagrams the time required by the receiver object to process the message is denoted by an-----
► Activation Box (Page 108)
► Simple Box
► Arrow
► Non of the above

Question No: 11 (Marks: 1) - Please choose one
A poorly designed interface can cause a user to make catastrophic errors is one of the motivations for GUI.
► True (Page 62)
► False

Muhammad Moaaz Siddiq – MCS (2nd)
mc100401285@Gmail.com
Campus:- Institute of E-Learning & Modern Studies (IEMS) Samundari

Question No: 12 (Marks: 1) - Please choose one
Identifying System Features include ------

► log important information
► conduct business
► analyze business results
► all of the above (Page 98)

Question No: 13 (Marks: 1) - Please choose one
Establishing responsibilities for objects includes
► Generalization Relationships
► Specialization Relationships
► **all of the above (Page 86)**
► identifying Association relationships

Question No: 14 (Marks: 1) - Please choose one
Which of the following is a fact finding method?
► Site visits
► **Prototyping**
► Study of similar systems
► All of given
Seven common fact-finding methods (Sampling, Research, Observation, Questionnaires, Interviews, Prototyping, Joint Requirements Planning) are introduced as a means to discover requirements.

Question No: 15 (Marks: 1) - Please choose one
Windows mobile is a popular mobile operating system which seen commonly on PDAs. Which of the following category pair(s) best describe(s) it?
► Application software, embedded software
► system software, web-based software
► application software, scientific software
► system software, embedded software

Question No: 16 (Marks: 1) - Please choose one
The Object Oriented approach
► improves the reusability of codes. (Page 83)
► makes objects less independent.
► increases testing time.
► complicates mapping of a system model to an implementation model.

The object-oriented approach improves the maintainability, reusability, and extensibility of the software Click here for Detail

Muhammad Moaaz Siddiq – MCS (2nd)
mc100401285@Gmail.com
Campus:- Institute of E-Learning & Modern Studies (IEMS) Samundari

MIDTERM EXAMINATION
2010

Question No: 1 (Marks: 1) - Please choose one
Most software continues to be custom built because

- ► Software is easier to build without using someone else's components.
- ► Off the shelf software components are not commonly available Click here for detail
- ► Component reuse is common in the software world
- ► Reusable components are too expensive to use

Question No: 2 (Marks: 1) - Please choose one
Which of the items listed below is not one of the software engineering layers?

- ► Tools
- ► Process
- ► Manufacturing Click here for detal
- ► Methods

Question No: 3 (Marks: 1) - Please choose one
Which of these people would not be likely to part of the FAST team?

- ► hardware and software engineers
- ► manufacturing representative
- ► marketing representatives
- ► senior financial officers A P R A C T I T I O N E R ' S A P P R O A C H (Page 305)

Question No: 4 (Marks: 1) - Please choose one
An state transition can only occur when triggered by a(n)_____

- ► actor
- ► collaboration attempt
- ► event
- ► none of the given

The evolution of the system depends on a sequence of state transitions triggered by a set of coming events.

Question No: 5 (Marks: 1) - Please choose one
A change becomes ---------- because of close presence of data and functions

- ► Localized (page 81)
- ► Private
- ► Global
- ► Accessible

Muhammad Moaaz Siddiq – MCS (2nd)
mc100401285@Gmail.com
Campus:- Institute of E-Learning & Modern Studies (IEMS) Samundari

Question No: 6 (Marks: 1) - Please choose one
A process which does not take input is called

- ► miracle process Miracle": Process has output, but no input Click here for detail
- ► core process
- ► secondary process
- ► all of the above

Question No: 7 (Marks: 1) - Please choose one
Data Store notation in DFDs presents.

- ► Data input
- ► Data output
- ► Data input and Data output (Page 54)
- ► non of the given

Question No: 8 (Marks: 1) - Please choose one
Coupling is a measure of ----------of a module or component.

- ► Independent (Page 71)
- ► Dependent
- ► Closeness
- ► All of the given

Question No: 9 (Marks: 1) - Please choose one
If a problem is identified and fixed at a -------stage in the software development process, it will cost much more than if it was fixed at and --------stage.

- ► eralier & lator
- ► after & before
- ► none of the above
- ► later and earlier (Page 17)

Question No: 10 (Marks: 1) - Please choose one
Once these requirements have been finalized, the ---------- process starts.

- ► Construction (Page 18)
- ► Development
- ► Maintenance phase
- ► Construction and Development

Question No: 11 (Marks: 1) - Please choose one
Identifying Whole-Part structures (Aggregations) means what are my ----------

- ► Components (Page 95)
- ► Structures
- ► Objecs
- ► Classes

Muhammad Moaaz Siddiq – MCS (2nd)
mc100401285@Gmail.com
Campus:- Institute of E-Learning & Modern Studies (IEMS) Samundari

Question No: 12 (Marks: 1) - Please choose one
Data design actually begins during the creation of the analysis model, not the architectural model.

- ► True Click here for detail
- ► False

Question No: 13 (Marks: 1) - Please choose one
System Architecture is important to consider because it helps in making ----------

- ► Mutual communication.
- ► Early design decisions.
- ► Reusable abstraction of a system.
- ► All of the above (Page 118)

Question No: 14 (Marks: 1) - Please choose one
Software architecture is "the ---------- of the components of a program/system, their interrelationships, and principles and guidelines governing their design and evolution over time."

- ► combination
- ► collection
- ► structure (Page 117)
- ► unification

Question No: 15 (Marks: 1) - Please choose one
Cohesion is about making sure each component does _____ thing and does it well.

- ► three
- ► two
- ► infinite
- ► one Click here for detail

Question No: 16 (Marks: 1) - Please choose one
Following are some statements associated with data flow diagrams. Identify the correct statement from among them.

- ► DFDs are used to model complex interfaces.
- ► DFDs are used to represent only functional processing, data stores and data movements between functions. DFD over flow charts(Page 2)
- ► DFDs depict only processes which can be decomposed.
- ► DFDs do not show external data sources and external data sinks

Muhammad Moaaz Siddiq – MCS (2nd)
mc100401285@Gmail.com
Campus:- Institute of E-Learning & Modern Studies (IEMS) Samundari

MIDTERM EXAMINATION
2010

Question No: 1 (Marks: 1) - Please choose one
UML (unified modeling language) analysis modeling focuses on the _____ .

- ► behavioral model and environment model.
- ► behavioral model and implementation model.
- ► user model and environmental model
- ► user model and structural model A P R A C T I T I O N E R ' S A P P R O A C H (Page 604)

Question No: 2 (Marks: 1) - Please choose one
The data flow diagram must be augmented by descriptive text in order to describe the functional requirements for a software product.

- ► True Click here for detail
- ► False

Question No: 3 (Marks: 1) - Please choose one
It is not possible to use ordinary data flow diagrams to model the functional requirements of real-time systems.

- ► True
- ► False Click here for detail

Question No: 4 (Marks: 1) - Please choose one
An object or class may further be classified on the basis of

- ► Behavior Driven attributes
- ► Data Driven attributes
- ► Responsibility Driven attributes
- ► All of the above (Page 85)

Question No: 5 (Marks: 1) - Please choose one
A public Interface provides a way for _____ with other Classes.

- ► Communication
- ► Accessibility Click here for detail
- ► Reaching
- ► All of the above

Question No: 6 (Marks: 1) - Please choose one
DFD Notation contains

- ► Data Store
- ► Extenal Agents
- ► Processes
- ► All of the given (Page 51)

Muhammad Moaaz Siddiq – MCS (2nd)
mc100401285@Gmail.com
Campus:- Institute of E-Learning & Modern Studies (IEMS) Samundari

Question No: 7 (Marks: 1) - Please choose one
A complex System evolves from a

- ► smaller system (Page 69)
- ► medium sysetem
- ► bigger system
- ► non of the given

Question No: 8 (Marks: 1) - Please choose one
Requirement engineering mainly deals with the ---------- of the system

- ► definition phase (Page 16)
- ► development phase
- ► maintenance
- ► non of the above

Question No: 9 (Marks: 1) - Please choose one
Insufficient user involvement leads to ---------- products.

- ► unacceptable (Page 19)
- ► ambigious
- ► dissatisfaction of customer to
- ► non of the above

Question No: 10 (Marks: 1) - Please choose one
Which one is not the purpose of Interaction Diagrams ?

- ► Model interactions between objects
- ► Assist in understanding how a system (a use case) actually works
- ► Identify responsibilities/operations and assign them to classes
- ► Identify dependencies among objecs (Page 106)

Question No: 11 (Marks: 1) - Please choose one
Collaboration diagrams have basically two types of components: objects and ----------

- ► messages (Page 111)
- ► methods
- ► classes
- ► non of the above

Question No: 12 (Marks: 1) - Please choose one
The scope description establishes the ----------between the system we are developing and everything else in the universe

- ► Boundary (Page 31)
- ► Balance
- ► Constraint
- ► None of the given

Muhammad Moaaz Siddiq – MCS (2nd)
mc100401285@Gmail.com
Campus:- Institute of E-Learning & Modern Studies (IEMS) Samundari

Question No: 13 (Marks: 1) - Please choose one
Which one is not a type of messages which Sequence Diagrams Depict

- ► Synchronous
- ► Asynchronous
- ► Create
- ► Update (Page 108)

Question No: 14 (Marks: 1) - Please choose one
What is the most crucial non-functional requirement of a system to control radiation dosages that are emitted as treatment for cancer?

- ► Security
- ► Reliability
- ► Usability
- ► Accuracy (not sure)

Question No: 15 (Marks: 1) - Please choose one
Given below are some statements associated with data flow diagrams. Identify the correct statement from among them.

- ► Data flow is made use of to model what systems do.
- ► Flows of data can take place from a process to a sink.
- ► All processes have to be levelled or decomposed.
- ► Context diagram shows the major system processes. (Page 54)

Question No: 16 (Marks: 1) - Please choose one
What would be the most suitable architecture to develop a commercial web page to do business transactions over the internet?

- ► Client server model (p129)
- ► Island model
- ► RAD model
- ► Repository model

MIDTERM EXAMINATION
2010

Question No: 1 (Marks: 1) - Please choose one
The first step in any OOA process model is to_____

- ► build an object-relationship model (p90)
- ► define collaborations between objects
- ► elicit customer requirements
- ► select a representation language

Muhammad Moaaz Siddiq – MCS (2nd)
mc100401285@Gmail.com
Campus:- Institute of E-Learning & Modern Studies (IEMS) Samundari

Question No: 2 (Marks: 1) - Please choose one
Dynamic components of an OOA model are _____

- ► not reusable
- ► sensitive to timing and event processing
- ► stable throughout the operational life of an application
- ► structural in nature

Dynamic components:
Focus on control and are sensitive to timing and event processing.
Dynamic view of Communication,
Dynamic view of Control and Time.

Question No: 3 (Marks: 1) - Please choose one
Events occur whenever a(n)_____

- ► actor and the OO system exchange information A P R A C T I T I O N E R ' S A P P R O A C H (Page 622)
- ► class operation is invoked
- ► messages are passed between objects
- ► all of the given

Question No: 4 (Marks: 1) - Please choose one
By following modern system engineering practices simulation of reactive systems is no longer necessary

- ► True
- ► False Click here for detail

Question No: 5 (Marks: 1) - Please choose one
Information flow represents the manner in which data and control

- ► are related to one another.
- ► **changeas each moves through the system.** A P R A C T I T I O N E R ' S A P P R O A C H (Page 312)
- ► will be implemented in the final design.
- ► none of the given

Question No: 6 (Marks: 1) - Please choose one
Which view should be consider first during software requirements analysis?

- ► actor view
- ► data view
- ► essential view
- ► **implementation view** A P R A C T I T I O N E R ' S A P P R O A C H (Page 316)

Question No: 7 (Marks: 1) - Please choose one
State Transition Diagram is helpful in determining

- ► **Business Understanding (Page 52)**
- ► Process Flow
- ► Data store
- ► Non of the given

Muhammad Moaaz Siddiq – MCS (2nd)
mc100401285@Gmail.com
Campus:- Institute of E-Learning & Modern Studies (IEMS) Samundari

Question No: 8 (Marks: 1) - Please choose one
A better Design has an objective achieve

- ► High Cohesion
- ► Low Cohesion
- ► Low Coupling
- ► **High cohesion and Low coupling** A P R A C T I T I O N E R ' S A P P R O A C H (Page 316

Question No: 9 (Marks: 1) - Please choose one
The process of defining attributes is called

- ► **What I know (Page 95)**
- ► Who know me
- ► Whom I know
- ► Non of the above

Question No: 10 (Marks: 1) - Please choose one
Which of the following is not an objective for building an analysis model?

- ► define set of software requirements
- ► describe customer requirements
- ► develop an abbreviated solution for the problem A P R A C T I T I O N E R ' S A P P R O A C H (Page 329)
- ► establish basis for software design

Question No: 11 (Marks: 1) - Please choose one
The output of this design process is a description of the

- ► Software Architecture (Page 115)
- ► Software Code
- ► Software
- ► Non of the above

Question No: 12 (Marks: 1) - Please choose one
Which of these characteristics are true of a data warehouse, but not a typical database?

- ► business level orientation and large size
- ► currency and correctness of information Click here for detail
- ► integration and non volatility
- ► all of the given

Question No: 13 (Marks: 1) - Please choose one
Identifying System Features include ------

- ► log important information
- ► conduct business
- ► analyze business results
- ► all of the above (Page 98)

Muhammad Moaaz Siddiq – MCS (2nd)
mc100401285@Gmail.com
Campus:- Institute of E-Learning & Modern Studies (IEMS) Samundari

Question No: 14 (Marks: 1) - Please choose one
The two main documents produced during this phase are Requirement Statement and Requirement pecification. They are also called Requirement Definition and ----------

- ► **Functional Specification (Page 25)**
- ► Mathematical specification
- ► System Specification
- ► None of the given

Question No: 15 (Marks: 1) - Please choose one
Project ---------- defines the concept and range of the proposed solution, and limitations identify certain capabilities that the product will not include

- ► **Scope (Page 30)**
- ► Agreement
- ► Plan
- ► None of the given

Question No: 16 (Marks: 1) - Please choose one
Windows mobile is a popular mobile operating system which seen commonly on PDAs. Which of the following category pair(s) best describe(s) it?

- ► **application software, embedded software (not sure)**
- ► system software, web-based software
- ► application software, scientific software
- ► system software, embedded software

MIDTERM EXAMINATION
2010

Question No: 1 (Marks: 1) - Please choose one
Control flow diagrams are.

- ► Needed to model event driven systems. Click here for detail
- ► Required for all systems.
- ► Used in place of data flow diagrams.
- ► Useful for modeling user interfaces.

Question No: 2(Marks: 1) - Please choose one
The Data dictionary contain description of each software.

- ► Configuration item.
- ► **Data object** A PRACTITIONER'S APPROACH (Page 356)
- ► Diagram
- ► Notation

Muhammad Moaaz Siddiq – MCS (2nd)
mc100401285@Gmail.com
Campus:- Institute of E-Learning & Modern Studies (IEMS) Samundari

Question No: 3(Marks: 1) - Please choose one
A cohesion class is one which emphasize -------unit of----.

- Single and multiple.
- Multiple and functionality
- Functional and single
- **Single and functional (Page 72)**

Question No: 4(Marks: 1) - Please choose one
Flow charts represent.

- **Sequence. (Page 50)**
- Random
- Parallel
- Non of above

Question No: 5(Marks: 1) - Please choose one
----- gives OO the ability to handle essential

- **Decentralization (Page 80)**
- Centralization
- Decentralization and Centralization
- Non of above

Question No: 6(Marks: 1) - Please choose one
In sequence Diagram events are organized in a-----time line

- **vertical (Page 106)**
- horizontal
- Vertical and Horizontal
- Non of above

Question No: 7(Marks: 1) - Please choose one
Asynchronous massages are denoted

- **Half Arrow (Page 109)**
- Simple Line
- Full Arrow
- Non of above

Question No: 8(Marks: 1) - Please choose one
Software crisis came in 1960 what is the main reason to for the crisis

- **Software development technique (Page 4)**
- Hardware

Muhammad Moaaz Siddiq – MCS (2nd)
mc100401285@Gmail.com
Campus:- Institute of E-Learning & Modern Studies (IEMS) Samundari

- Software
- Non of above

Question No: 10 (Marks: 1) - Please choose one
central role of the software requirement Document in entire development process is related to
- Project planning
- Project tracing
- Change control
- **All of above (Page 19)**

Question No: 11 (Marks: 1) - Please choose one
The scope description establishes the ---------- between the system we are developing and everything else in the universe. Project planning
- **Boundary (Page 31)**
- System
- limitation
- None of above

Question No: 12 (Marks: 1) - Please choose one
which one is not the type of massage which sequence diagram depict
- Synchronous
- asynchronous
- Create
- **Update (Page 108)**

Question No: 13 (Marks: 1) - Please choose one
cohesion is about making sure each component does---------- thing and does it well
- Three
- infinite
- one A P R A C T I T I O N E R ' S A P P R O A C H (Page 381)
- two

Question No: 14 (Marks: 1) - Please choose one
what is the most important software quality of a web based transaction
- efficiency
- Modularity
- **usability** click here for detail
- Security

Muhammad Moaaz Siddiq – MCS (2nd)
mc100401285@Gmail.com
Campus:- Institute of E-Learning & Modern Studies (IEMS) Samundari

Muhammad Moaaz Siddiq – MCS (2nd)
mc100401285@Gmail.com
Campus:- Institute of E-Learning & Modern Studies (IEMS) Samundari